Hour 3
Ponies

MY LITTLE PONY: FRIENDSHIP IS MAGIC

Part 1: Cutie Marks

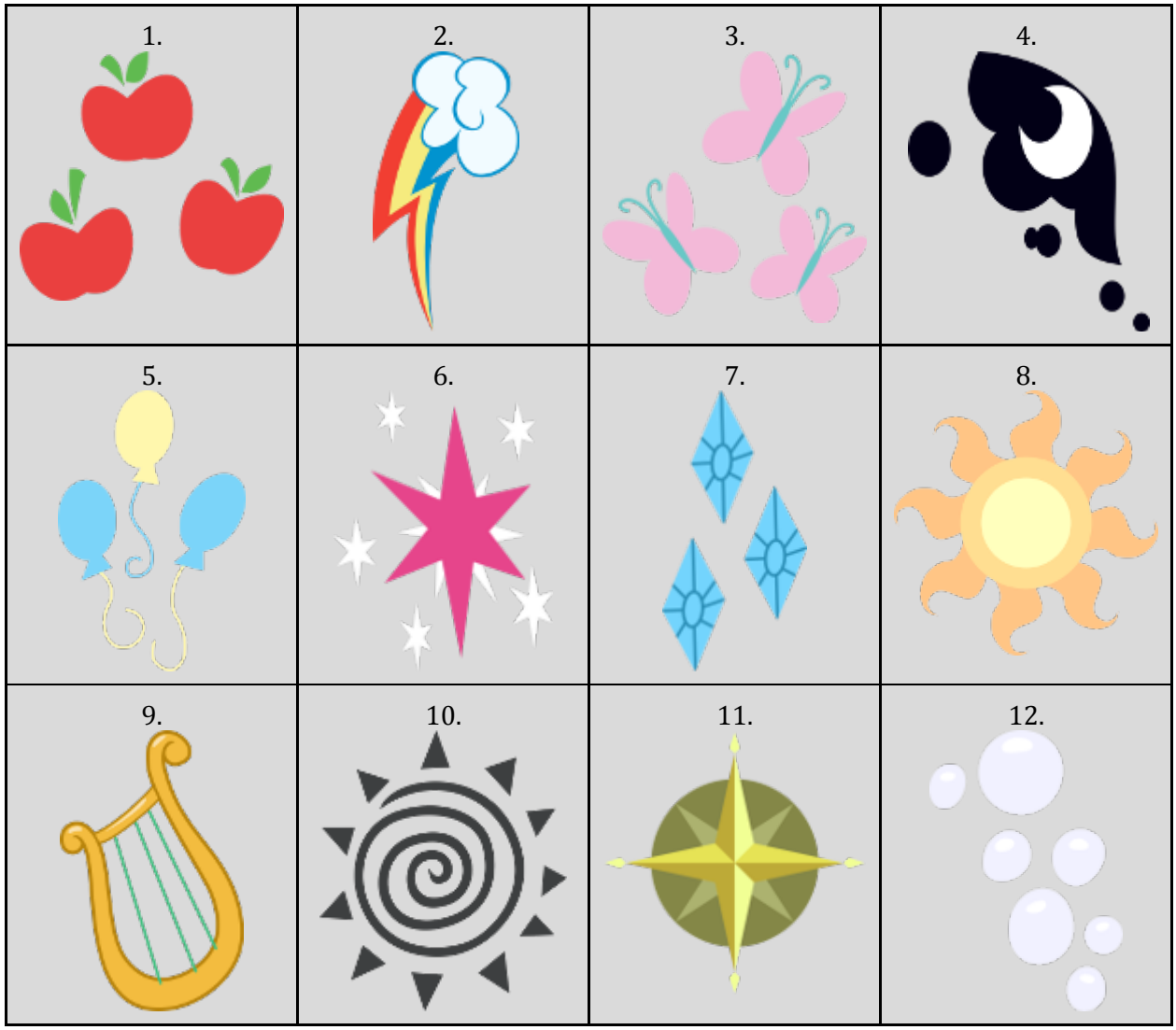

Every adult pony in MLP: FiM-- and a few non-ponies too-- can be identified by the "cutie mark" on their flank, which symbolizes their calling in life. Identify the Friendship is Magic character associated with each of the following symbols.

Part 2: Cities of Equestria

Identify the cities in the MLP: FiM universe from screenshots.
(HINT: The answer is a horse pun. The answer is always a horse pun.)

13.

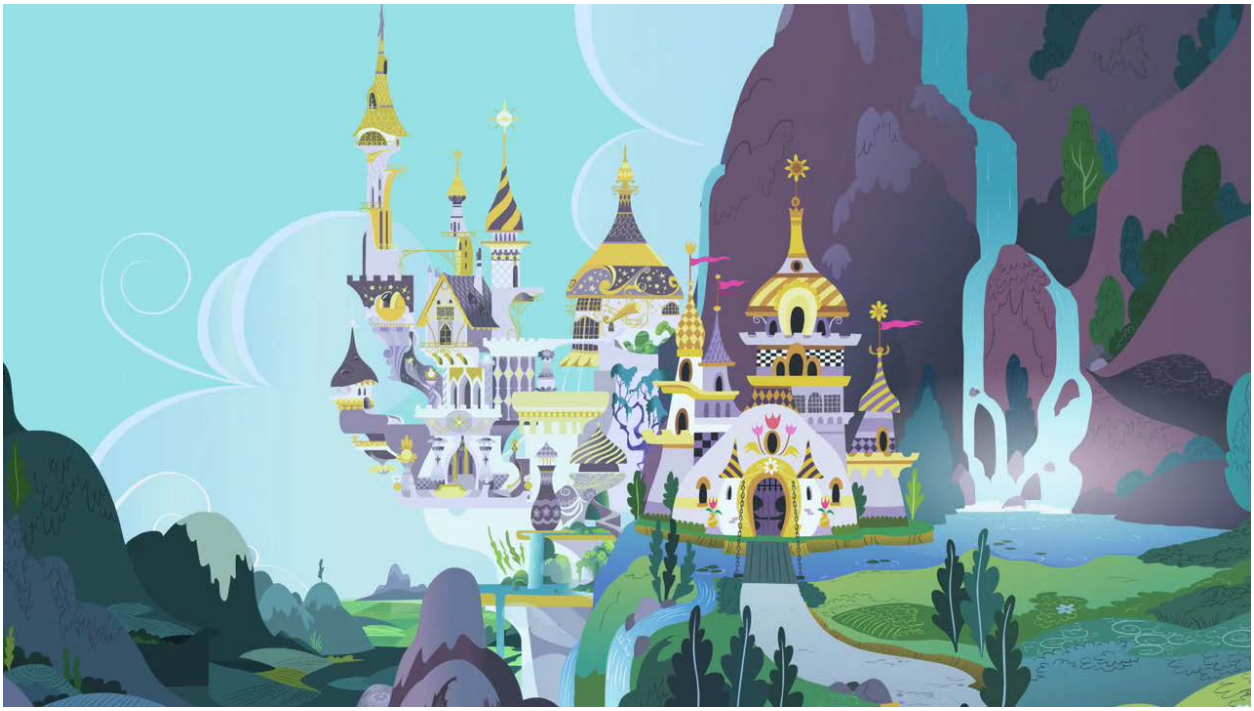

14.

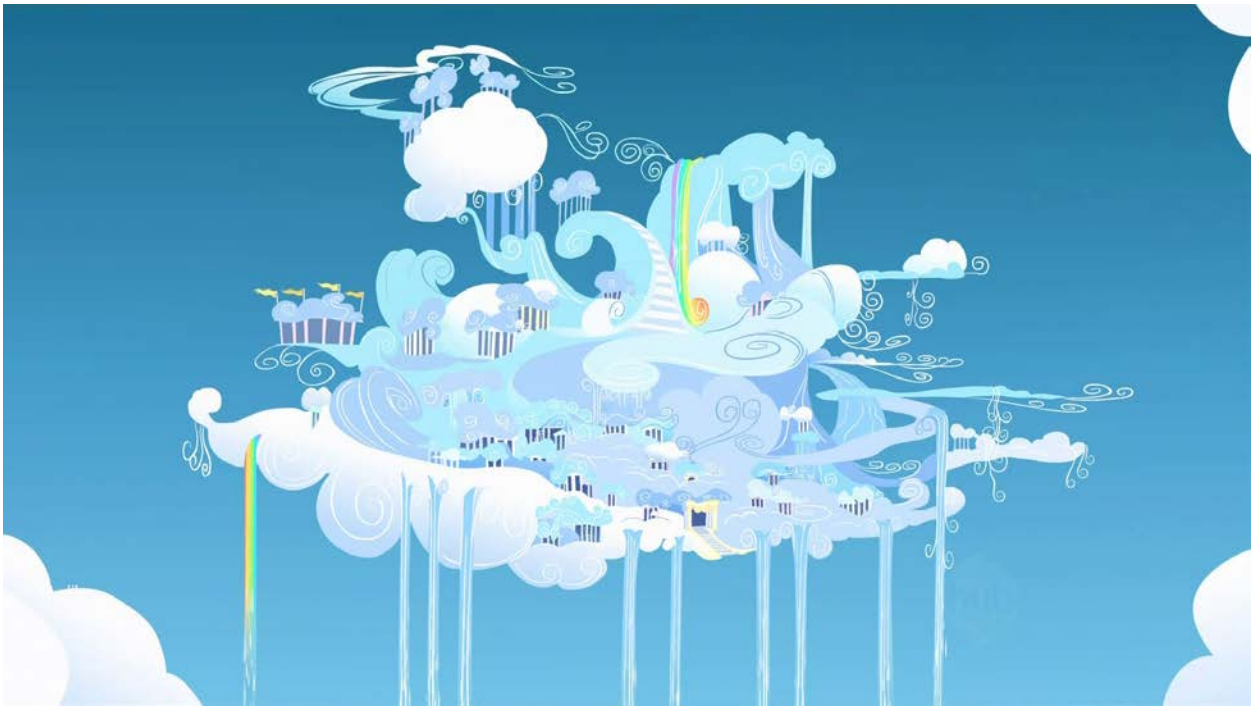

15.

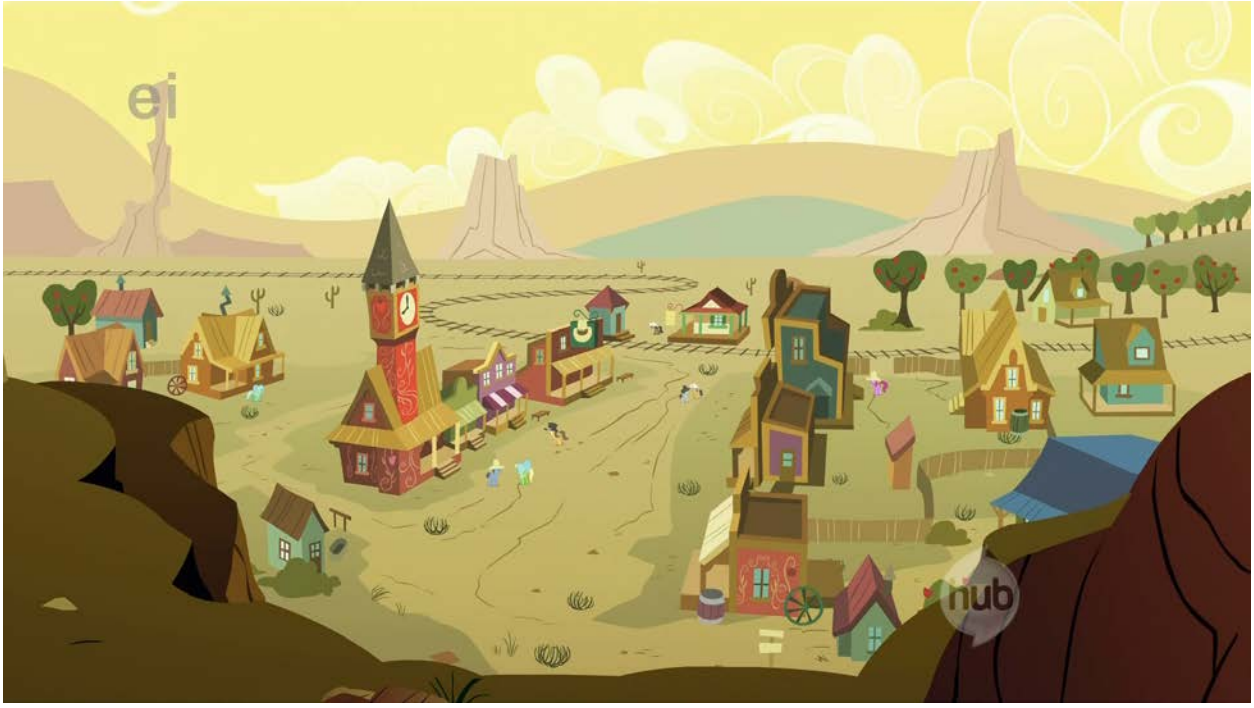

16.

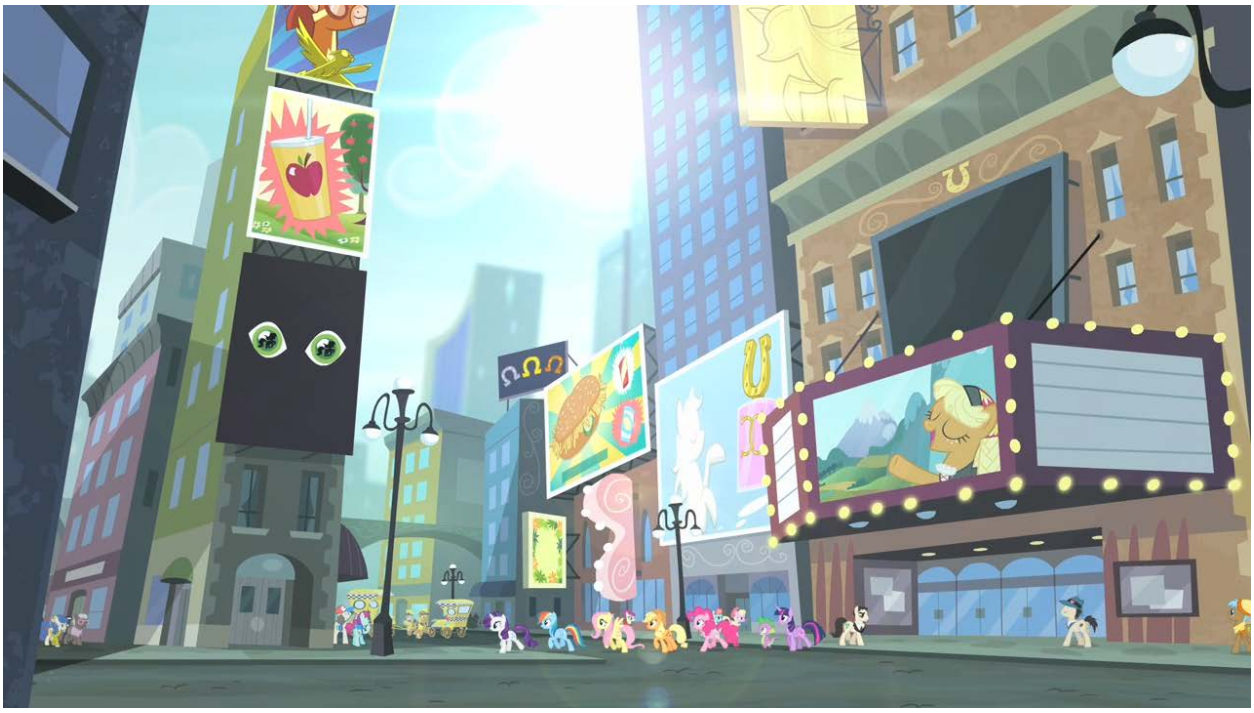

17.

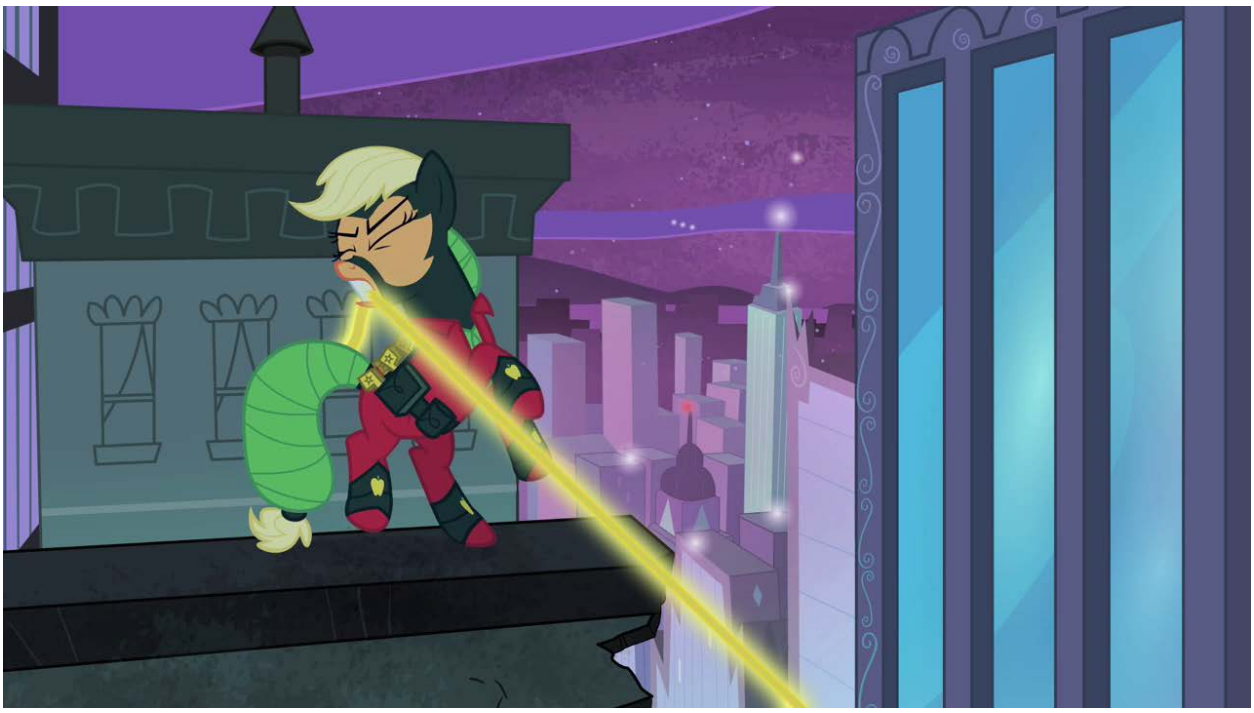

Part 3: Rule 85 of the Internet
"If it exists, there is a pony of it."

In each of the following pictures, identify the movie, TV show, video game, or other pop culture property that has been gratuitously ponified.

18.

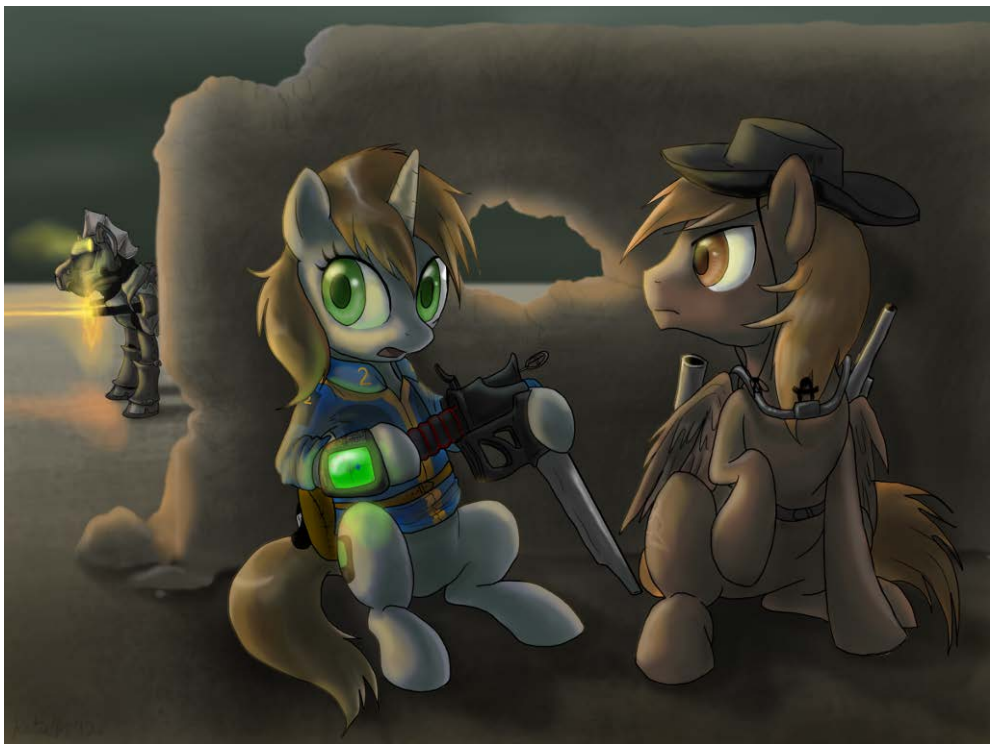

19.

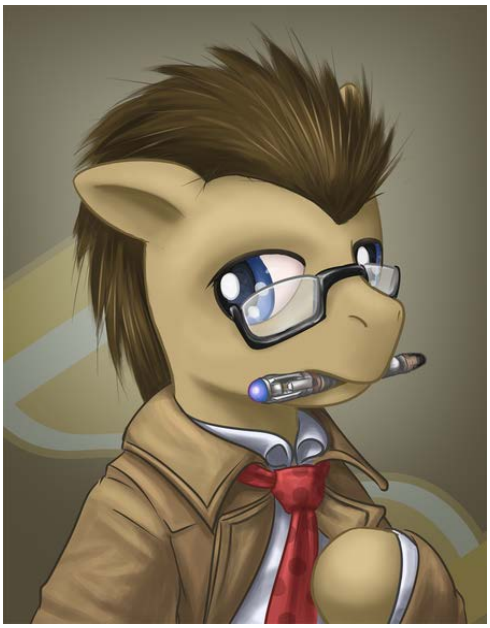

20.

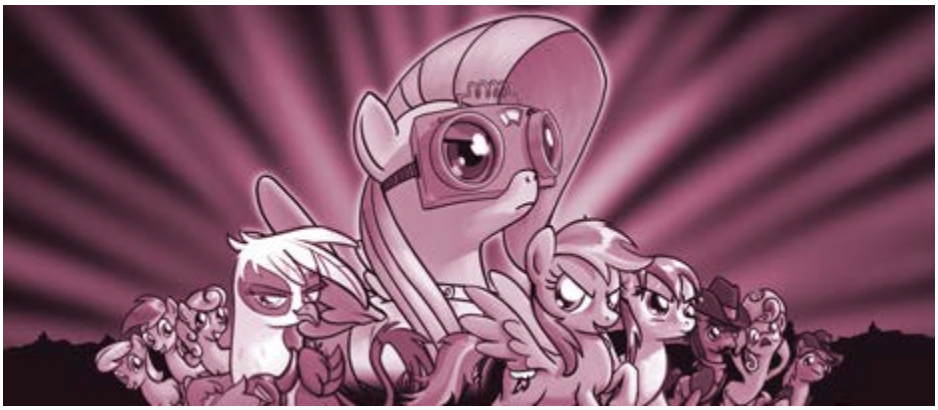

21.

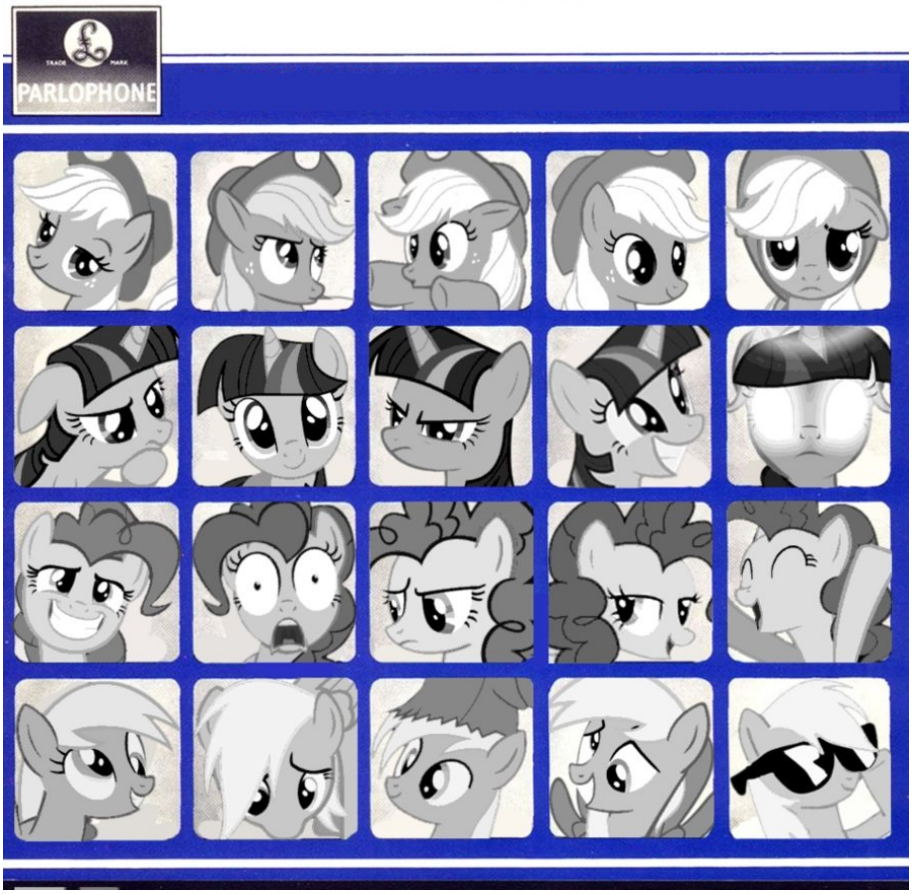

22.

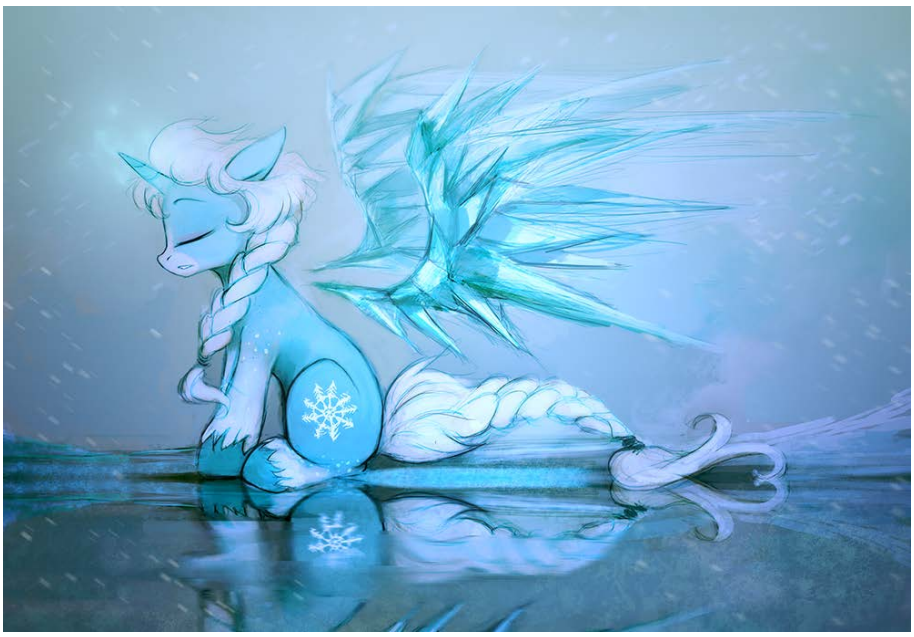

23.

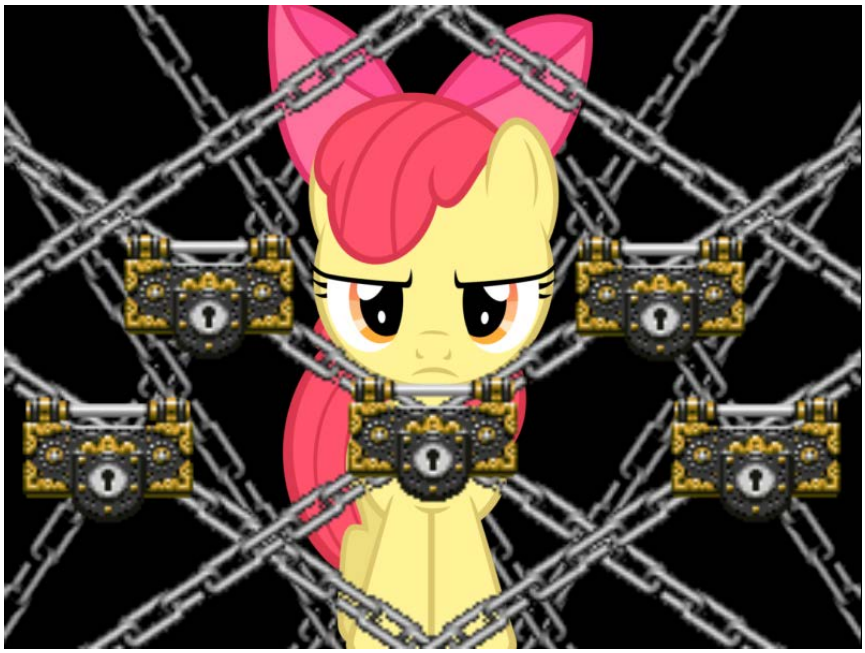

24.

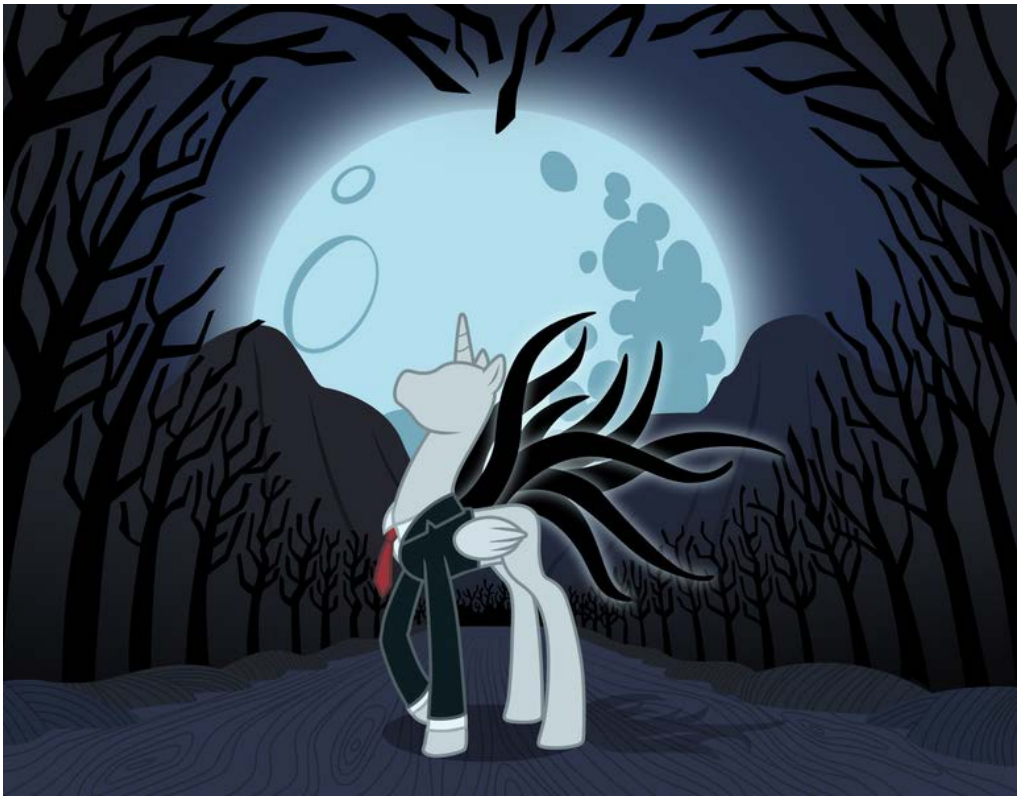

25.

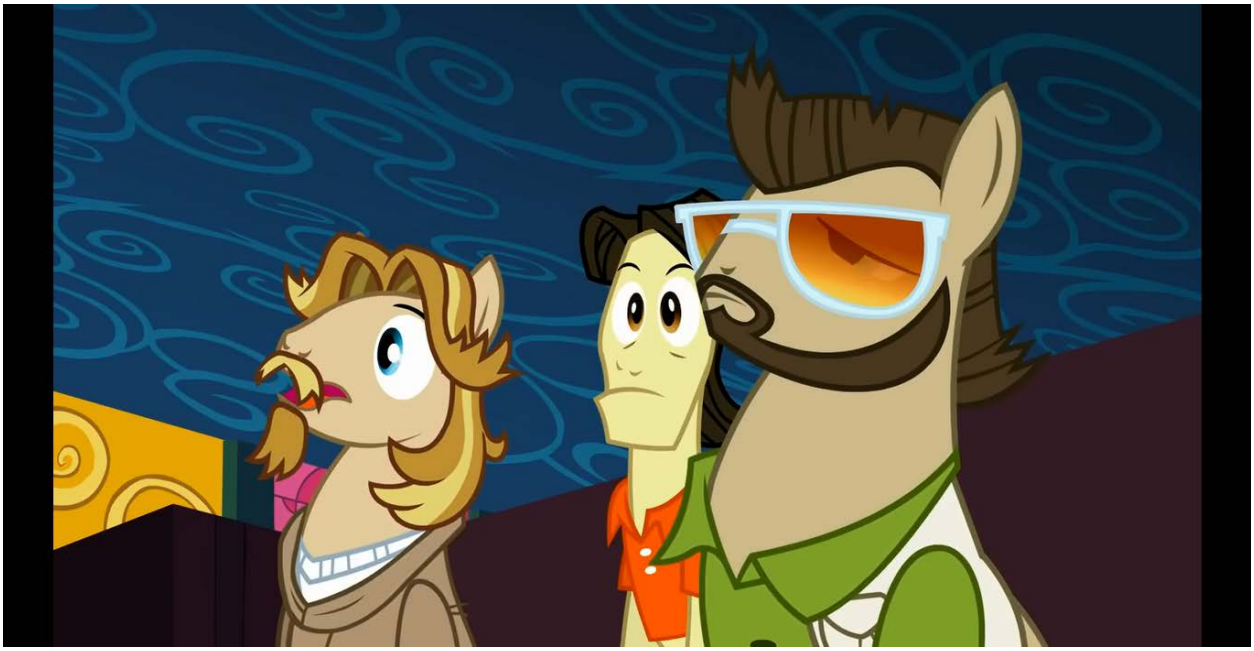

26.

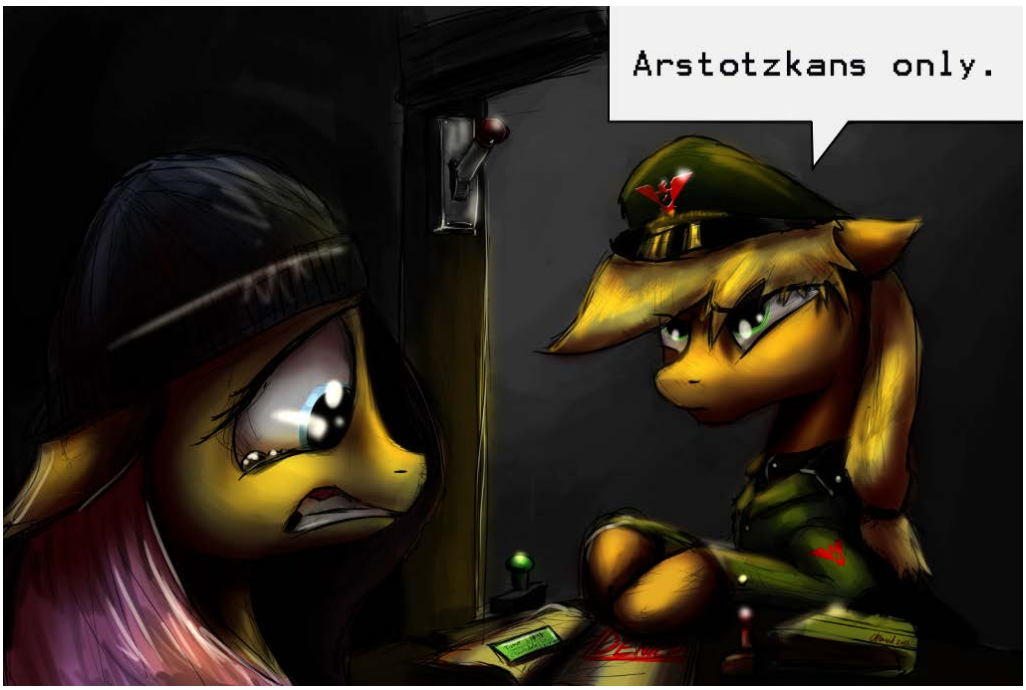

27.

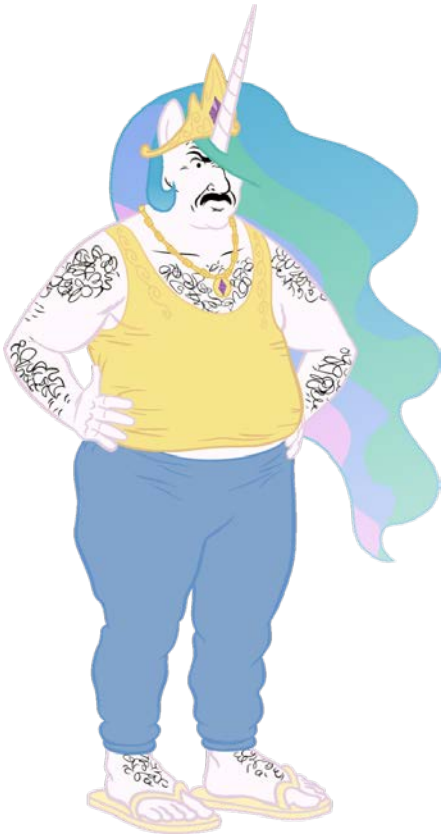

SLIGHTLY LARGER PONIES

Part 4: Pony Anatomy

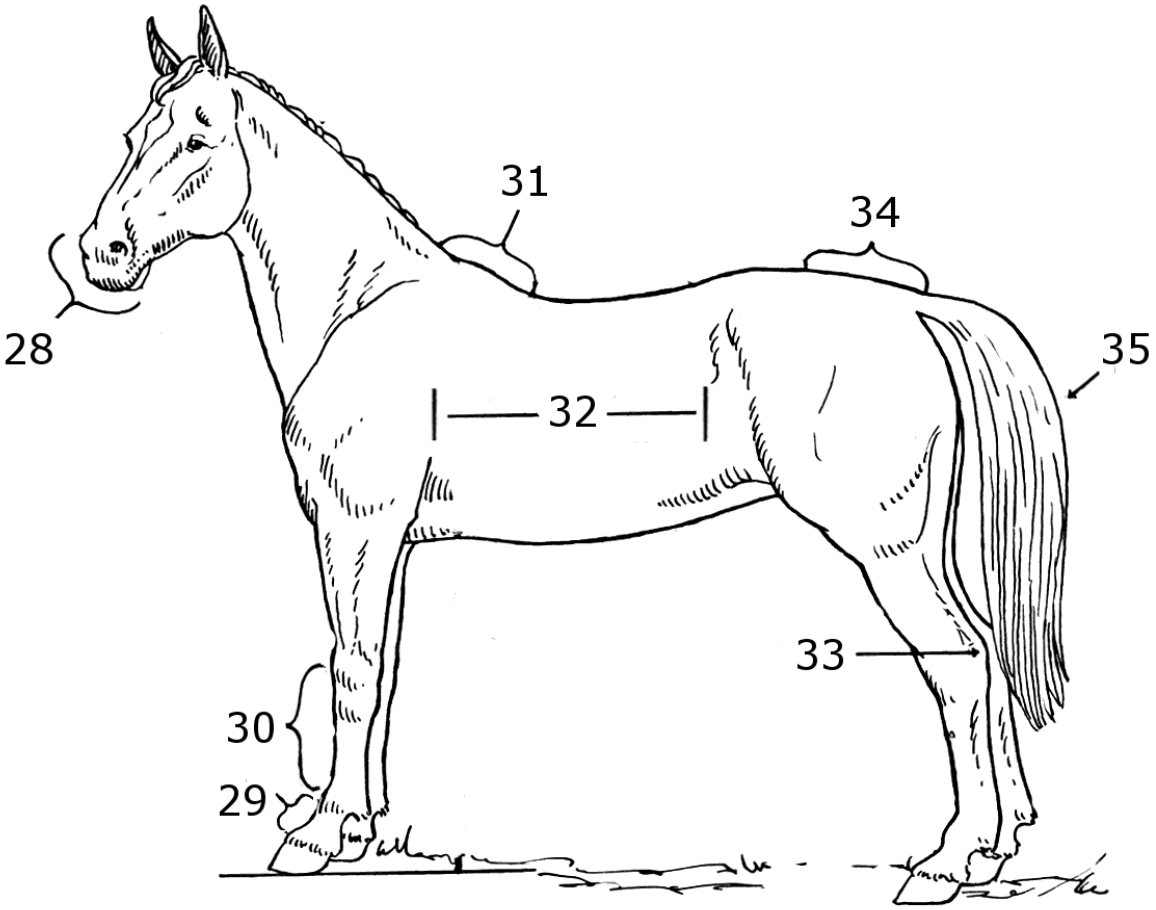

Identify the anatomical term for each numbered part of the horse in the diagram below.

Part 5: Ponies in Fiction

Given the name of a fictional character, name the horse they ride.

36. Squire Gordon

37. Gandalf

38. Wilbur Post

39. Link [from Zelda]

40. Sir Gawain

41. Odin

42. Xena

43. Gumby

44. Ichabod Crane

45. Woody [from Toy Story]

46. Mrs. Piggle-Wiggle

47. Jack Woltz

Part 6: Ponies in Music

48. What "bachelor looking for a partner" invited you to "come on and jump on it" in the 1996 R&B song "Pony"?

49. How many days does the narrator of "A Horse With No Name" spend crossing the desert?

50. What three horses do the guys plan to bet on in "Fugue for Tinhorns" from "Guys & Dolls"?

51. What does a "big black horse" ask KT Tunstall to do in a 2005 hit song?

52. What ceremonially offered food item causes Katy Perry to turn her would-be suitor into a cup of water in the music video for "Dark Horse"?

53. If you're going to the Camptown Races, which horse is, apparently, the right one to bet on?

54. What song's music video gave rise to the dance move variously referred to as the "pony trot," the "horse-riding dance," and the "invisible horse dance"?

Part 7: Ponies at the Racetrack

Given the pictures and their dates of birth and death, identify the famous racehorses.

55.

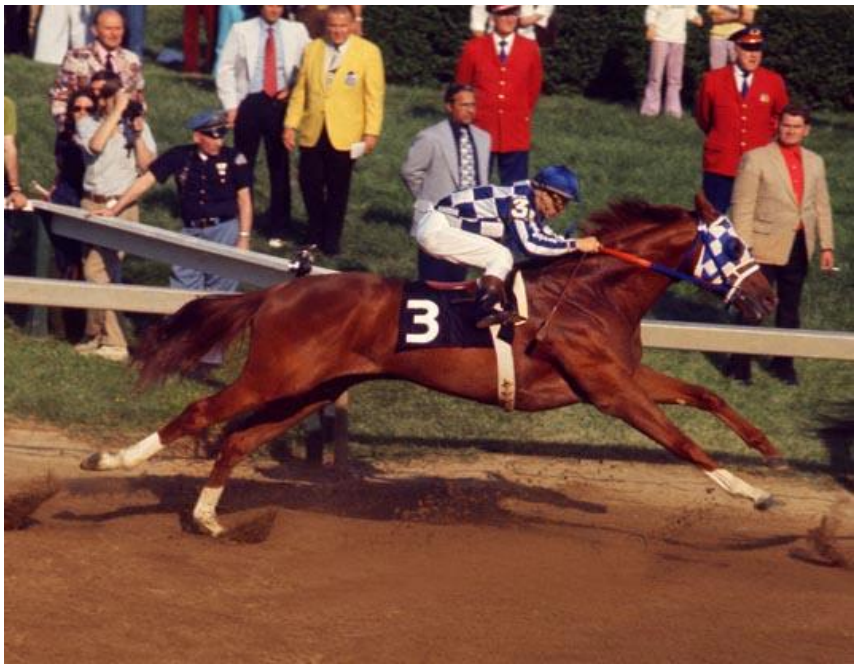

1970-1989

56.

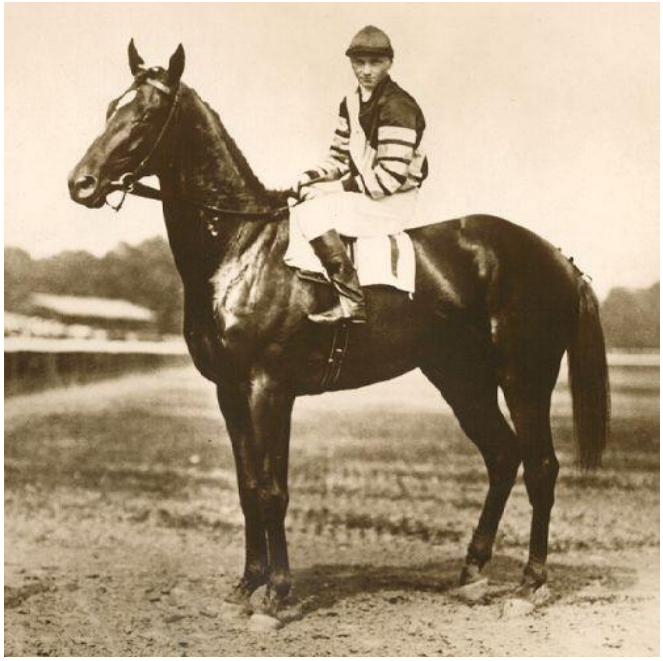

1917-1947

57.

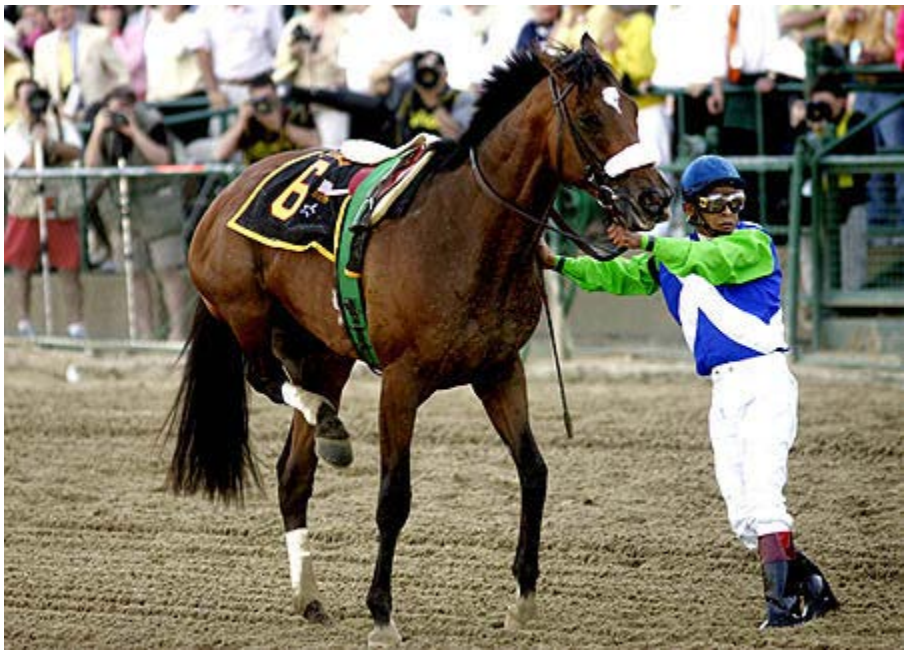

2003-2007

58.

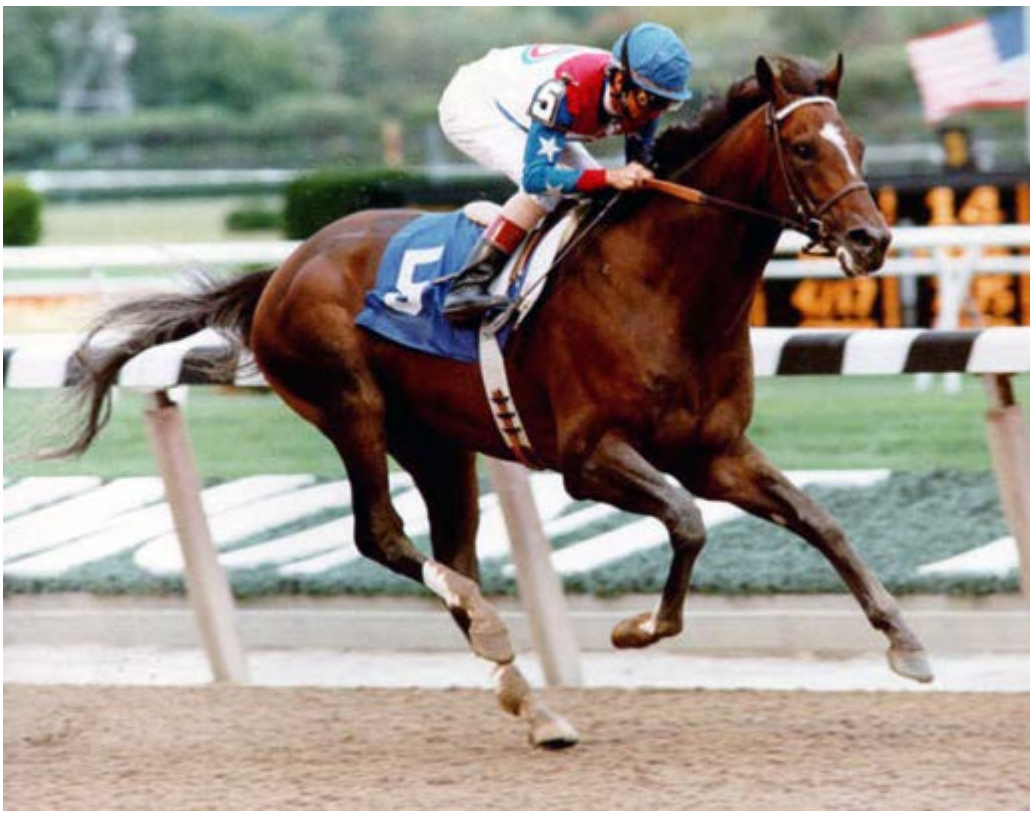

1990-date

59.

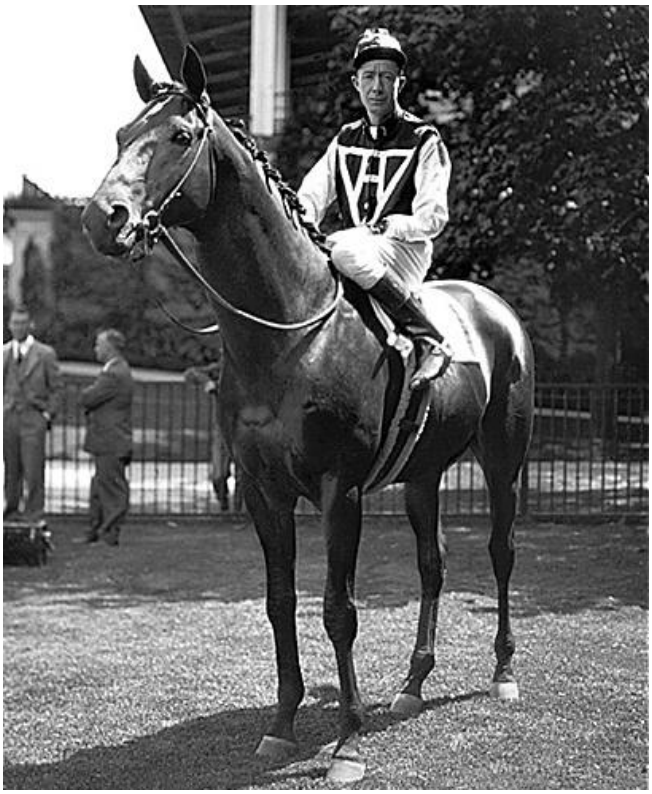

1933-1947

60.

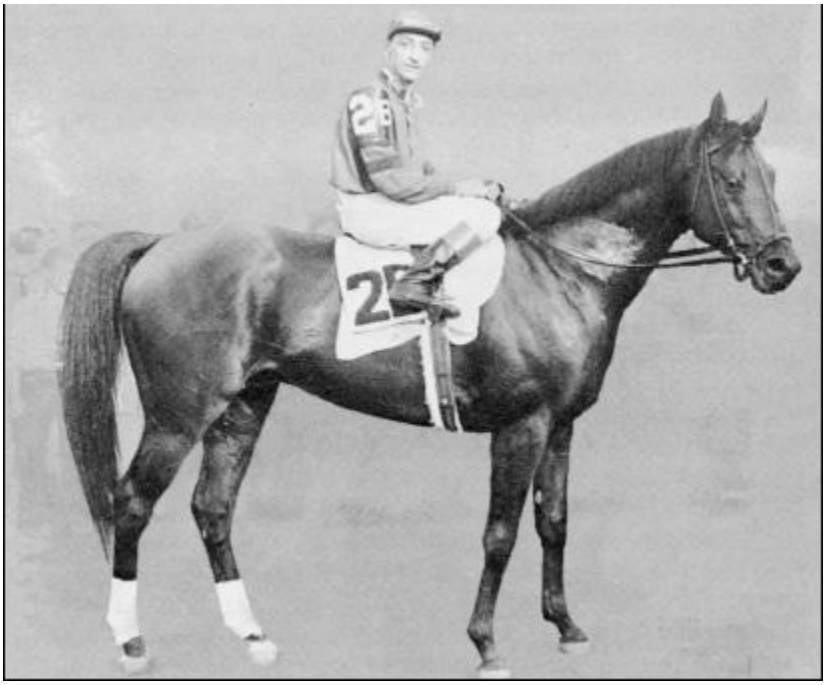

1945-1970