National Landmarks

Part 1: National Parks

	Name the American national park
1	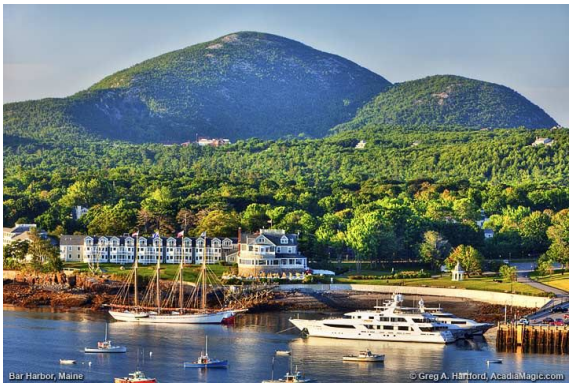
2	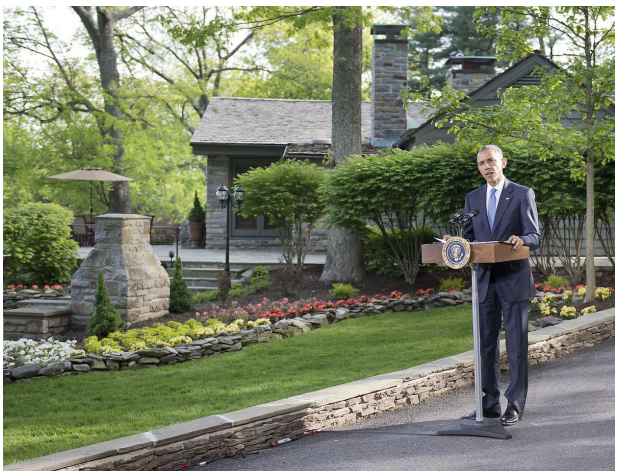
3	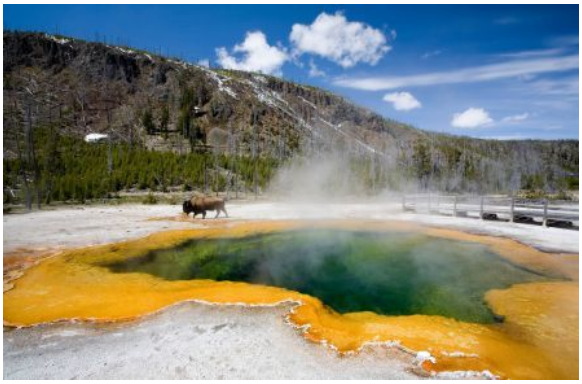

4	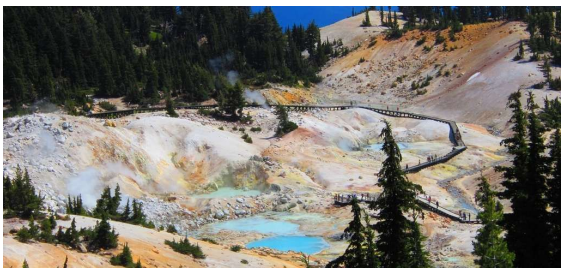
5	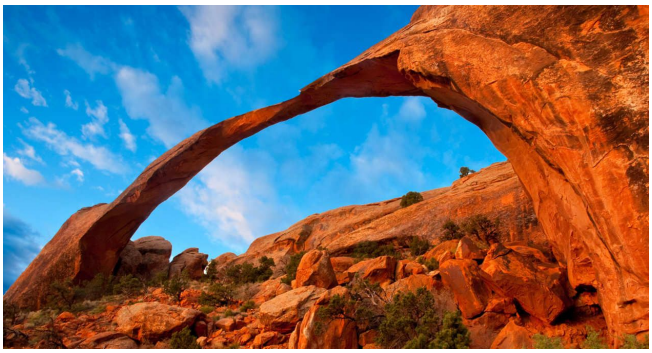
6	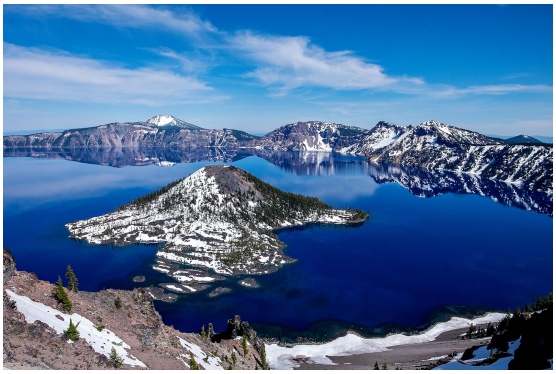
7	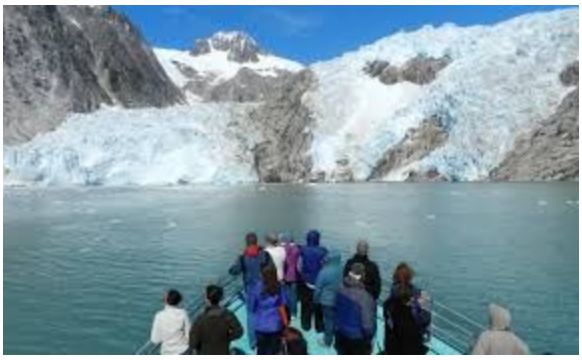

8	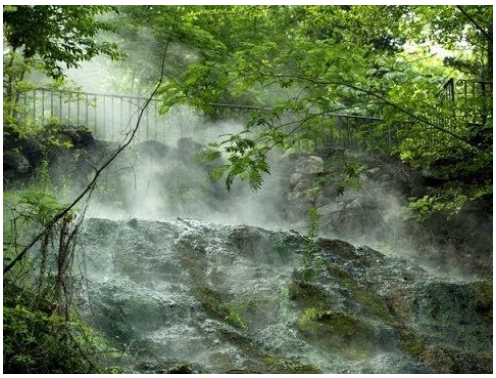
9	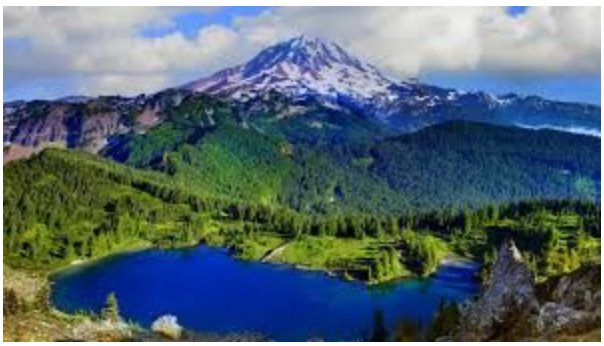
10	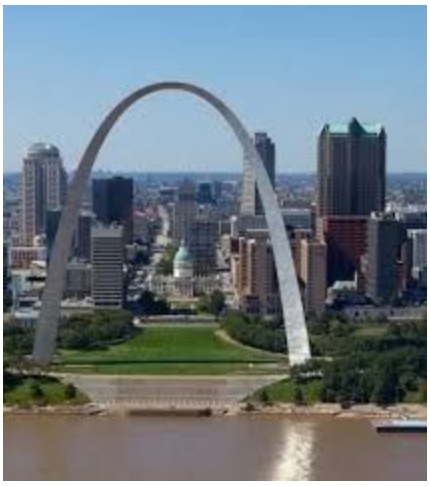
11	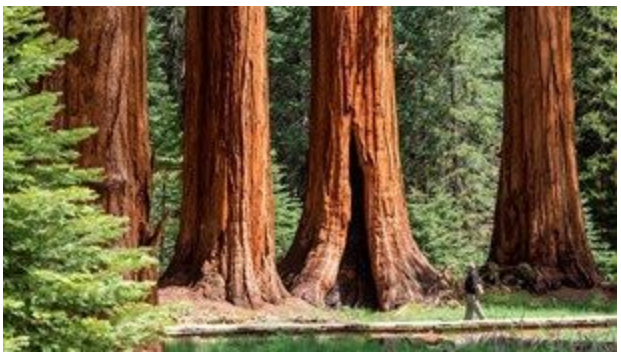

12	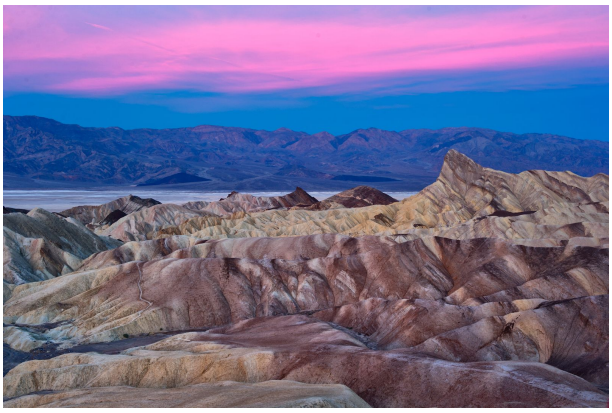
13	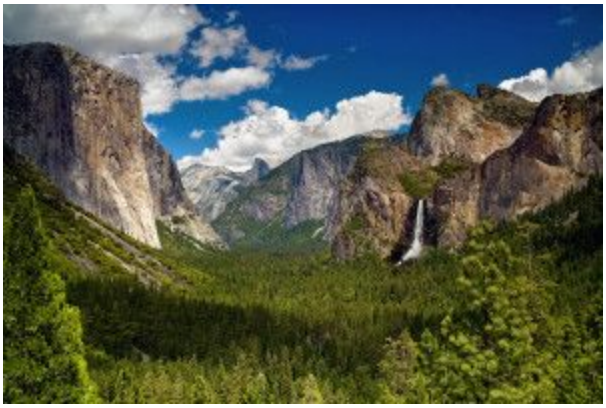
14	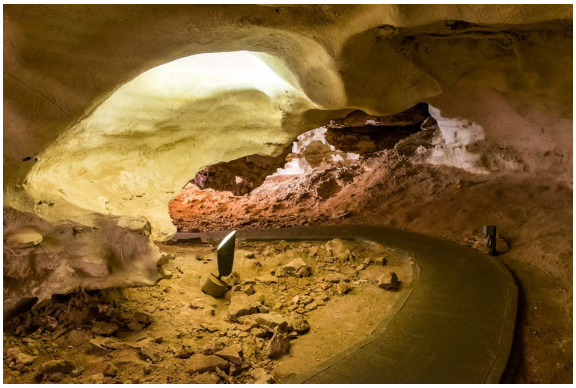
15	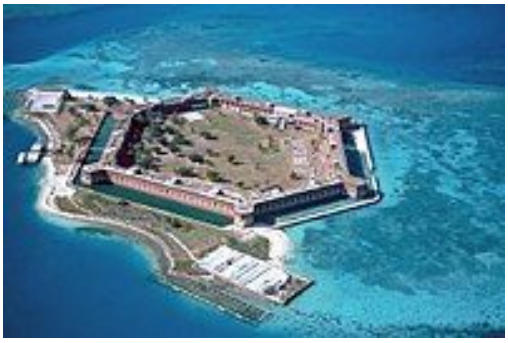

16	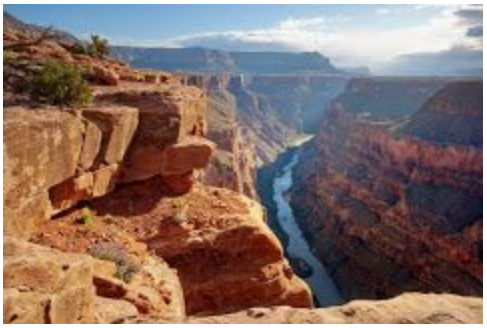
17	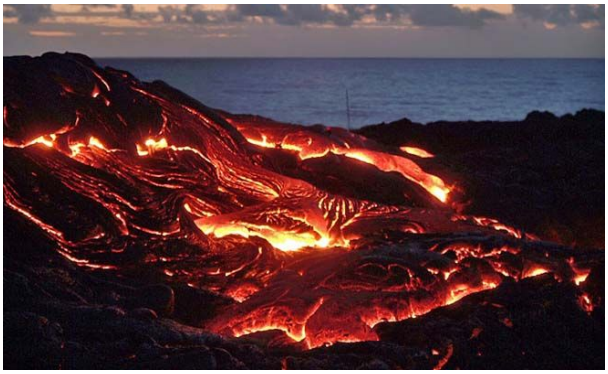
18	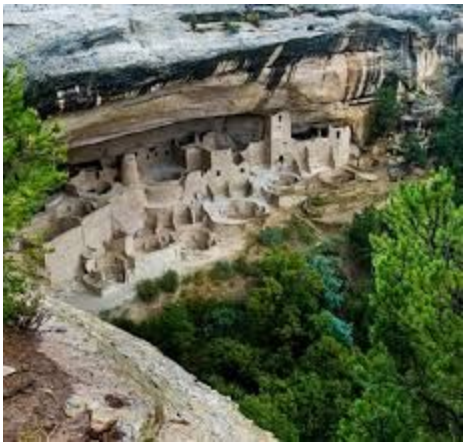

19	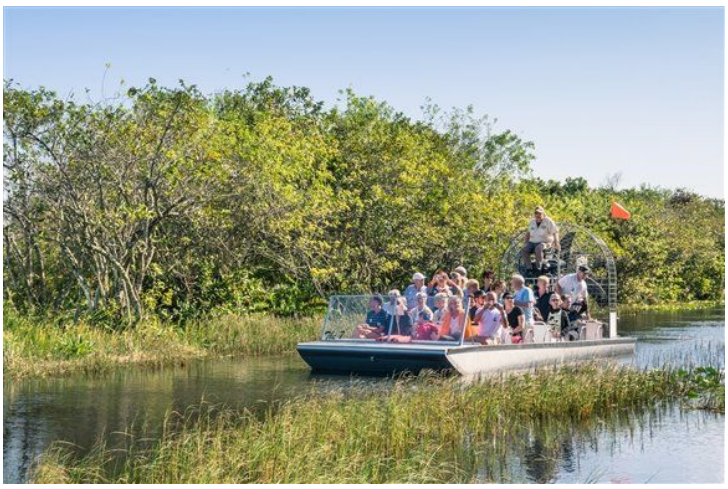
20	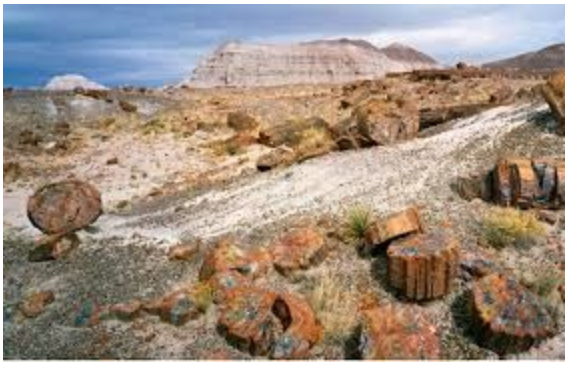
21	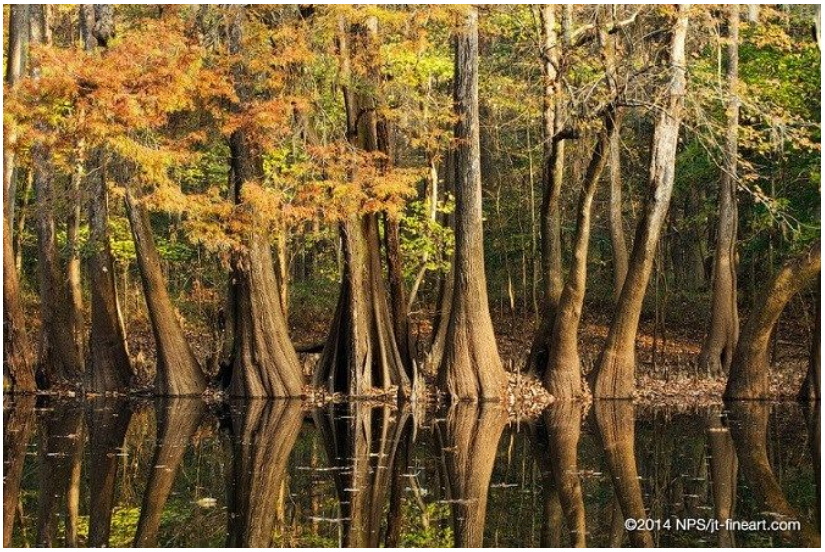

22	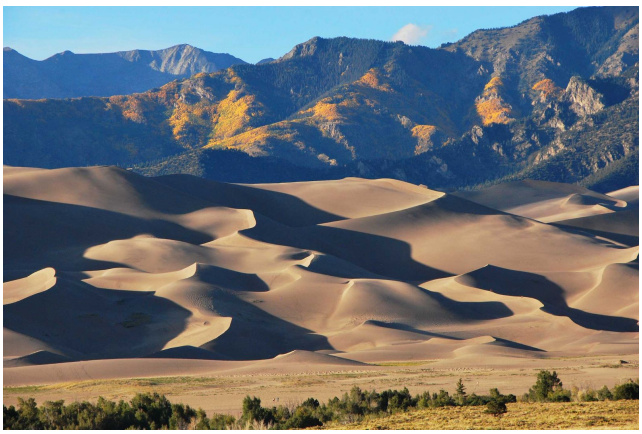
23	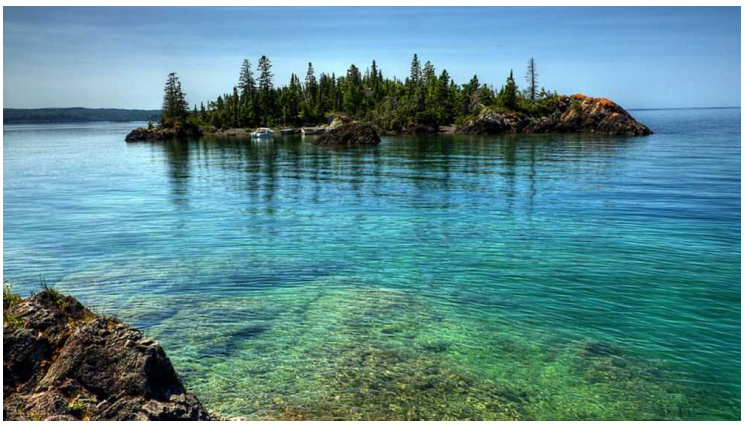

Part 2: National Monuments

	Name the American national monument
24	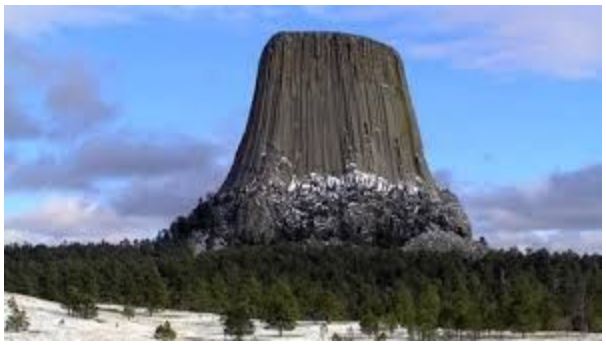

25	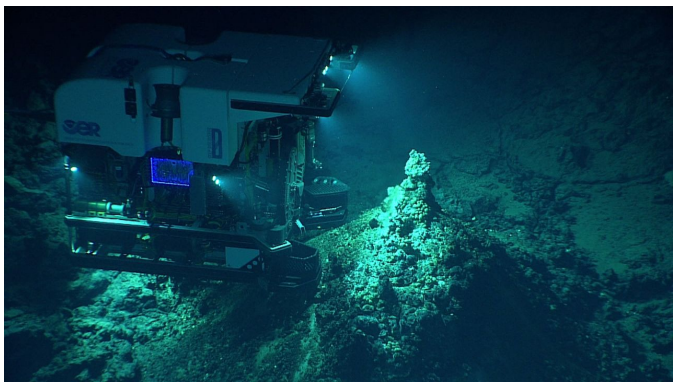
26	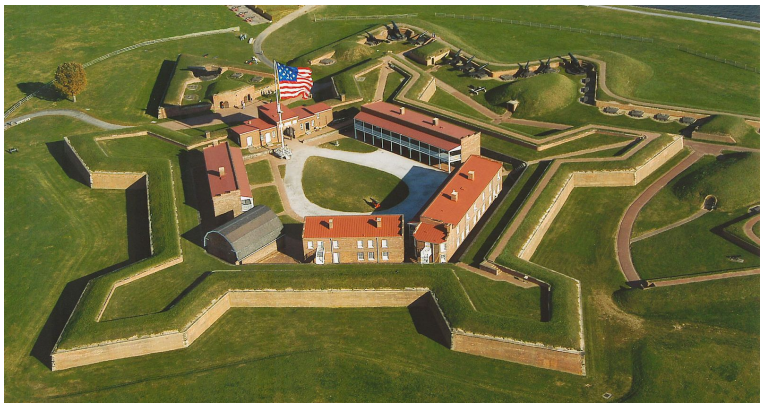
27	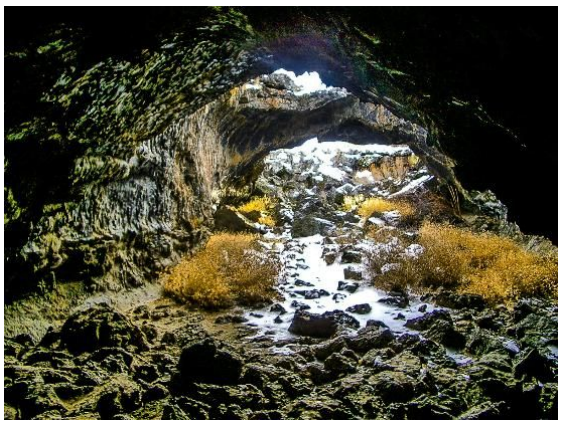

28	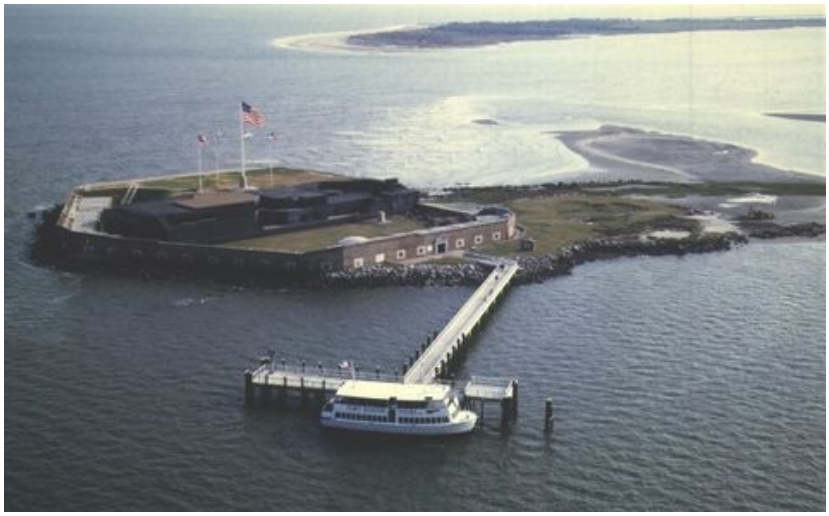
29	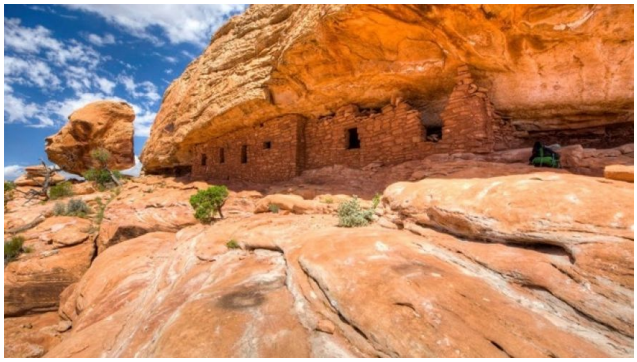
30	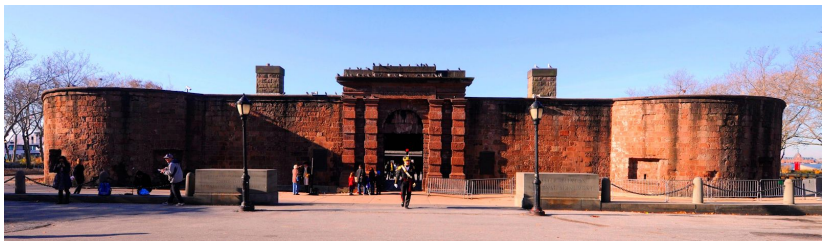
31	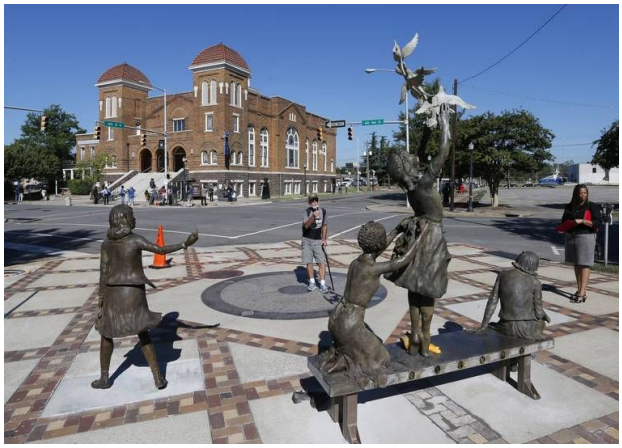

32	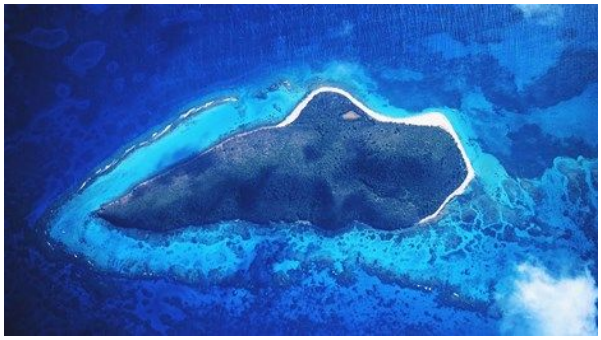
33	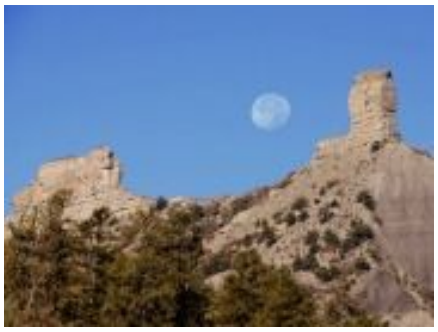
34	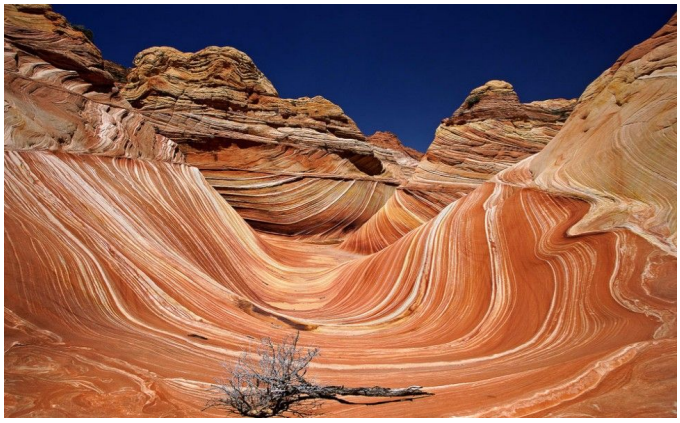
35	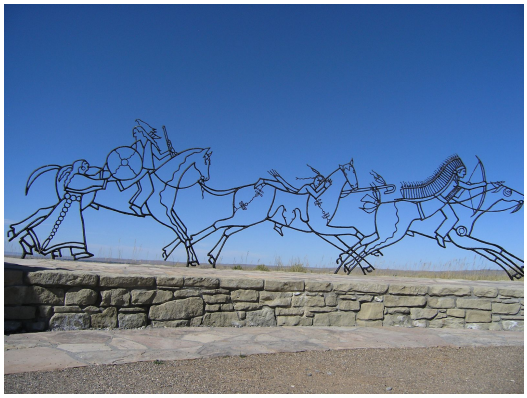

36	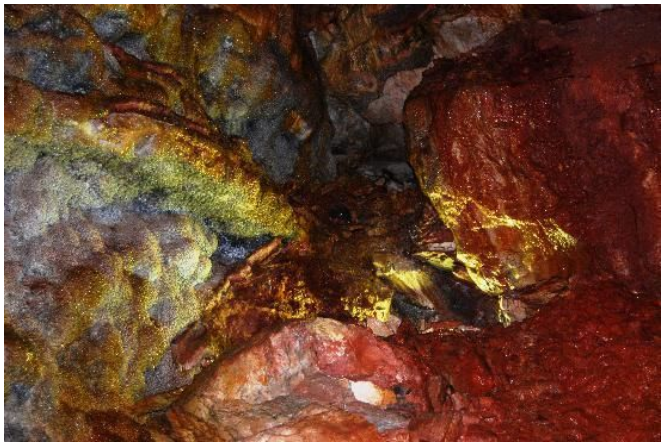
37	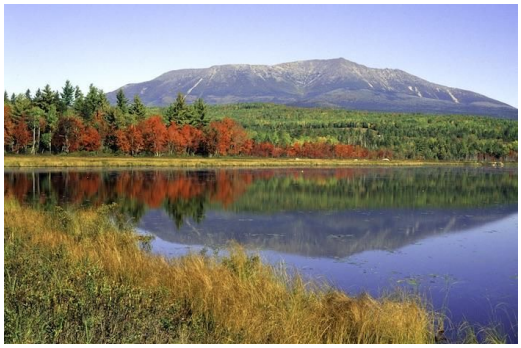
38	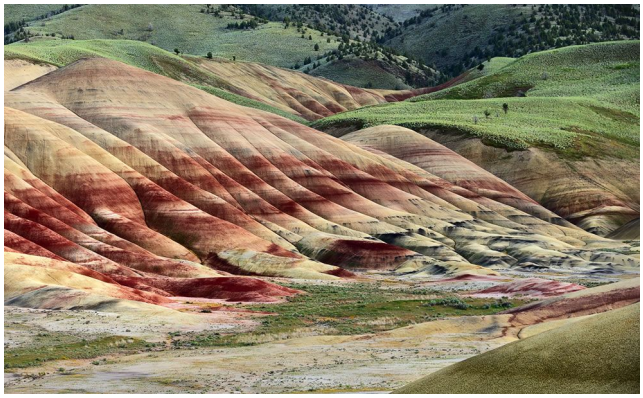
39	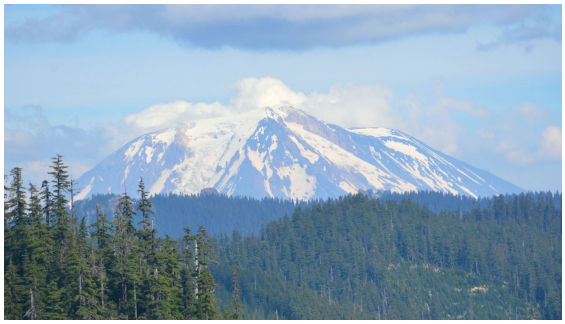

40	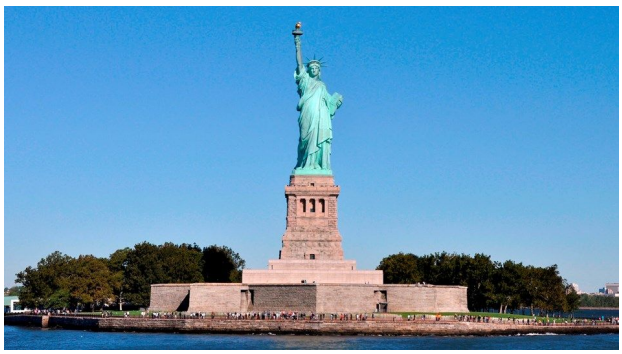
41	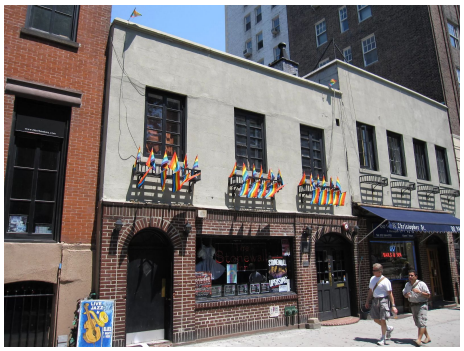

Part 3: National Museums

	Name the American national museum
42	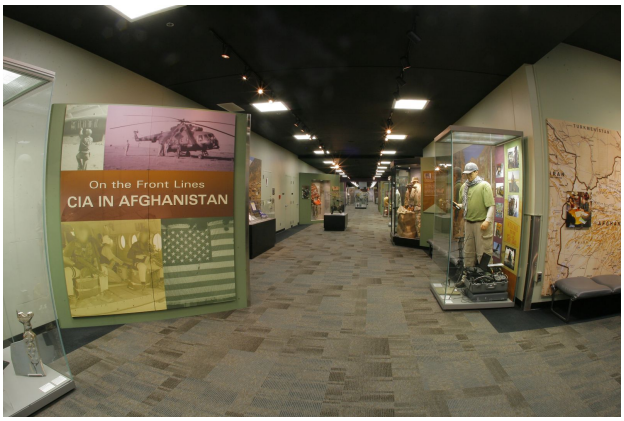

43	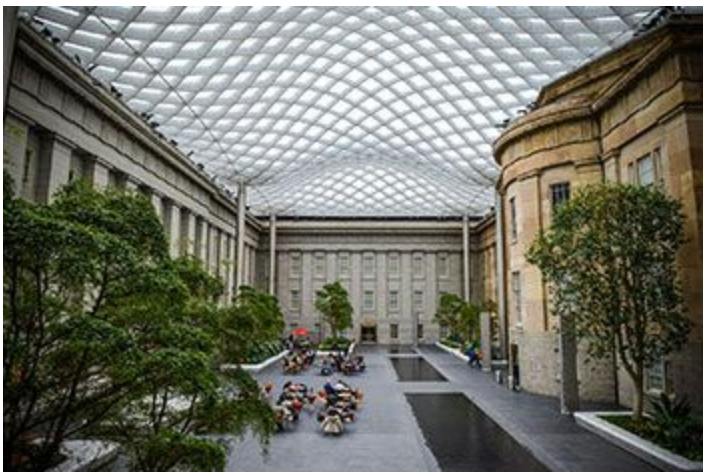
44	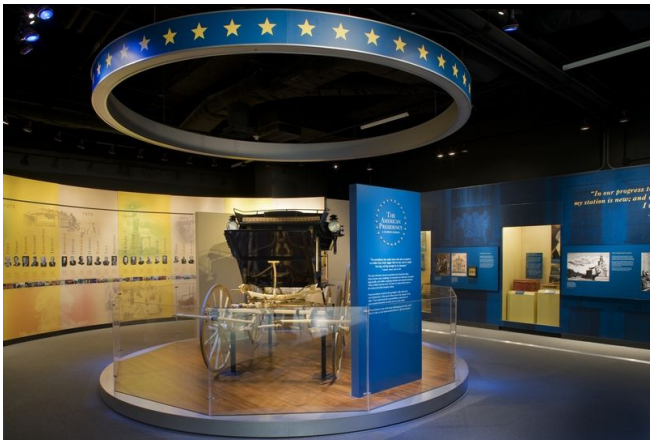
45	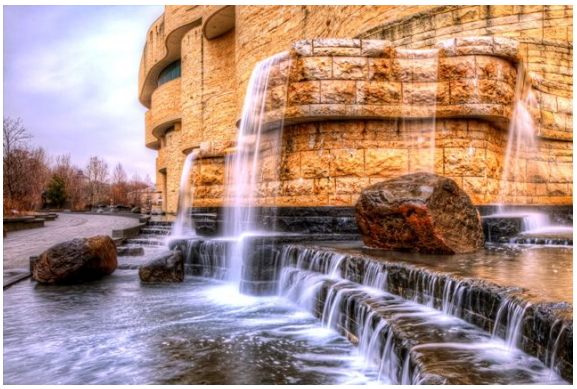

46	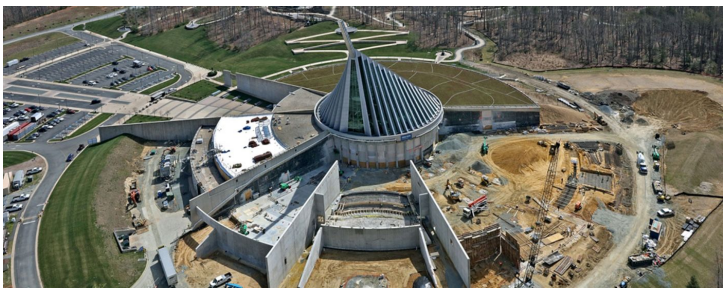
47	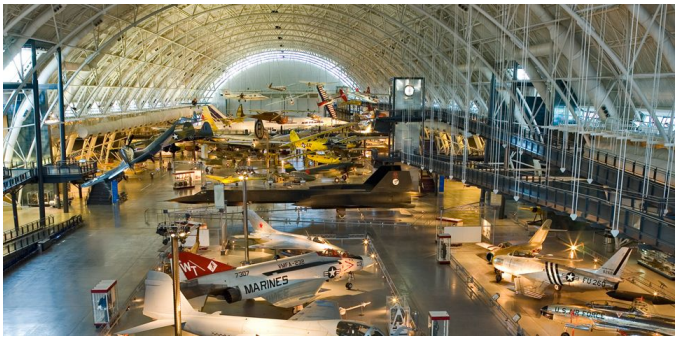
48	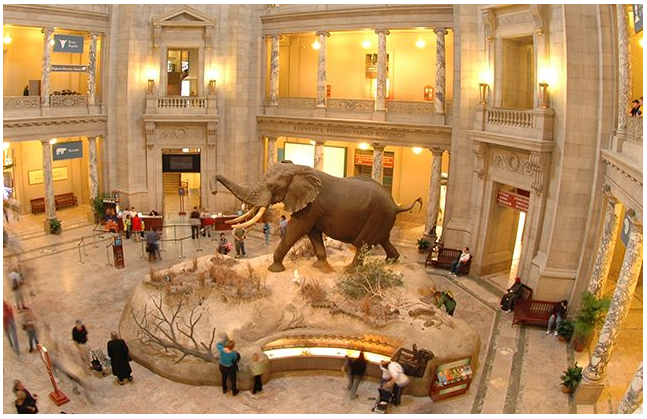
49	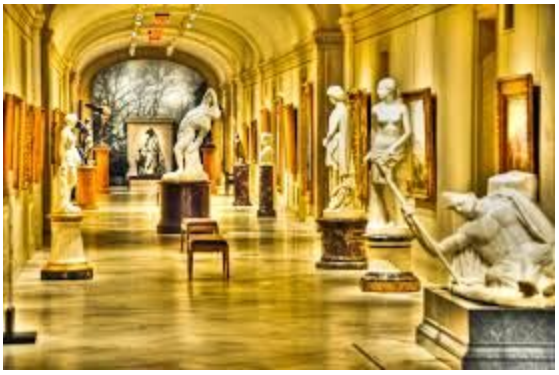

50	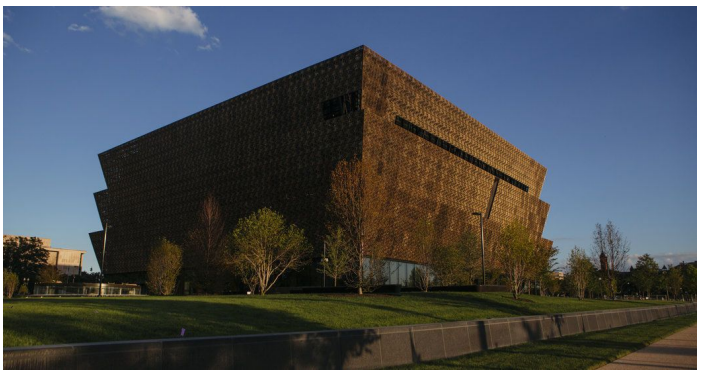
51	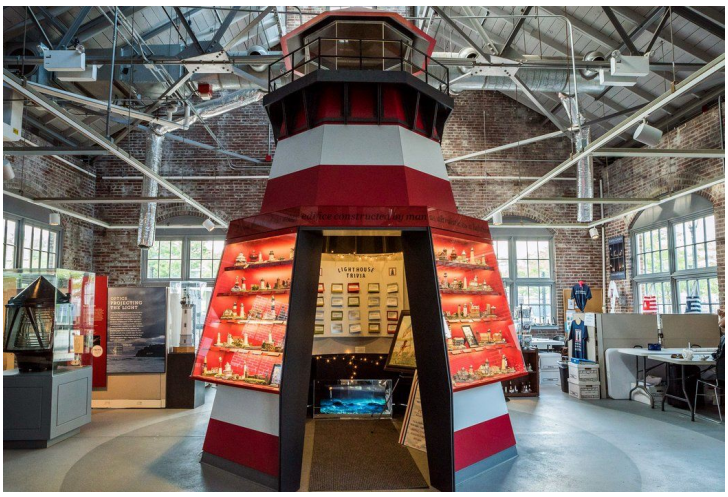